How Do You Count the Number of Waves in a Wave Pattern?
Video Notes

What is a Wavelength?

All wave patterns consist of a repeating unit that repeats itself over and over again.

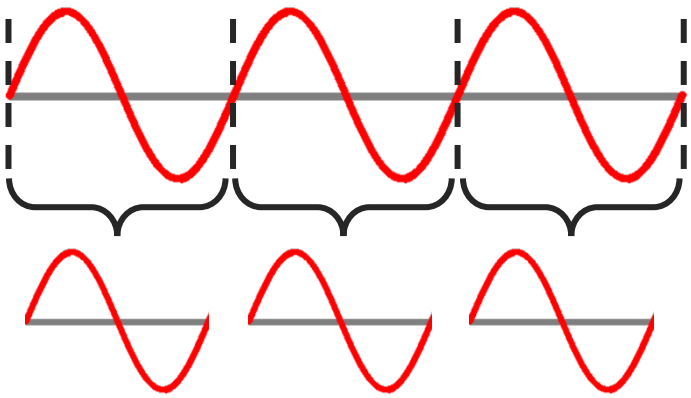

A wavelength is the length of the repeating unit in a wave pattern?

The repeating unit represents "one full wave."

Recognizing *Half-Waves* and *Quarter Waves*:

Full Wave

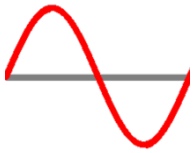

Half Waves

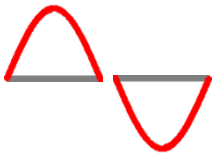

Quarter Waves

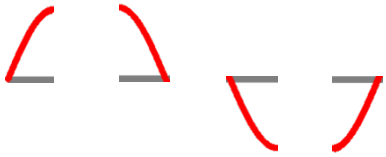

Counting Waves

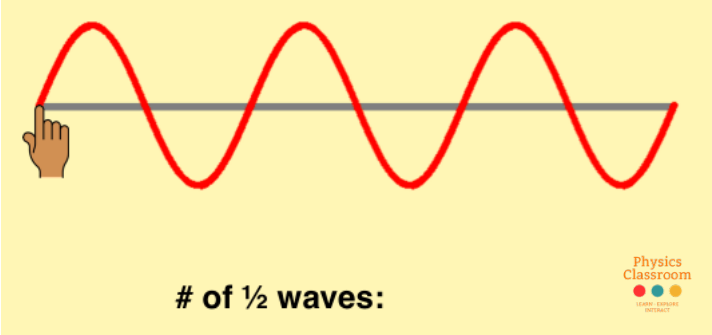

Put your finger at the start of the pattern and trace over the pattern, counting by half-waves.